Name:
Date:

GEOGRAPHY OF AFRICA

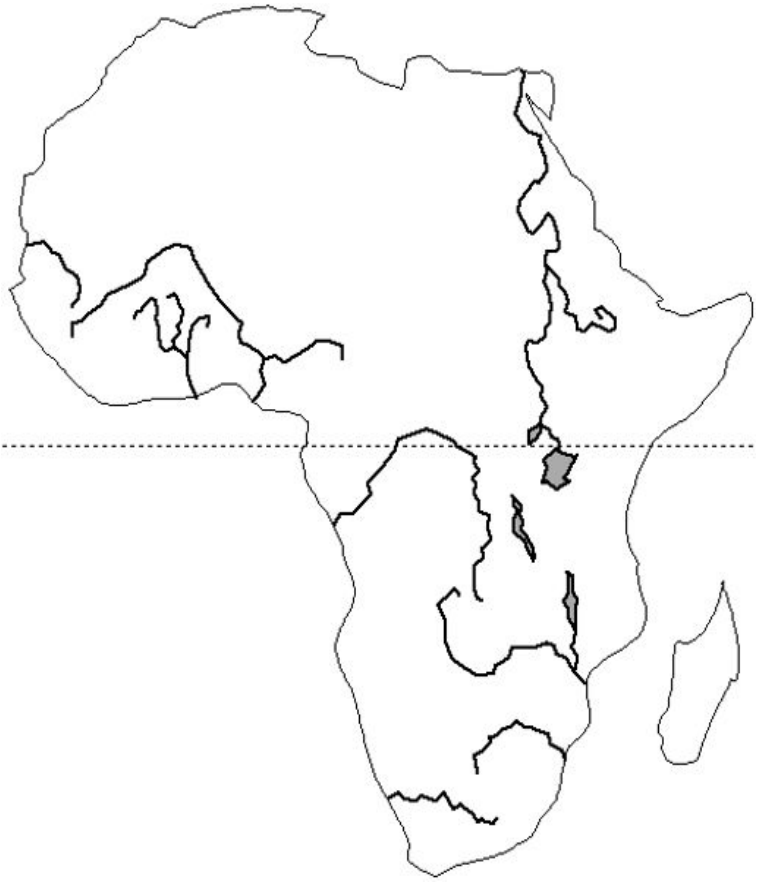

Part A: Label the map with the number for the correct physical feature

1.)Sahara Desert
2.)The Sahel
3.)Tropical Rainforest
4.)Congo River
5.)Niger River
6.)Nile River
7.)Lake Tanganyika
8.)Lake Victoria
9.)Atlas Mountains
10.)Kalahari Desert

Part B: For each picture, label which physical feature the picture is showing

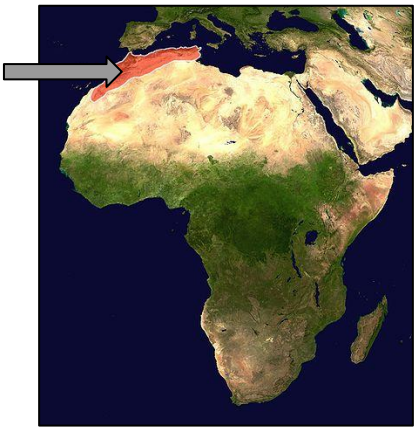

1.)_____

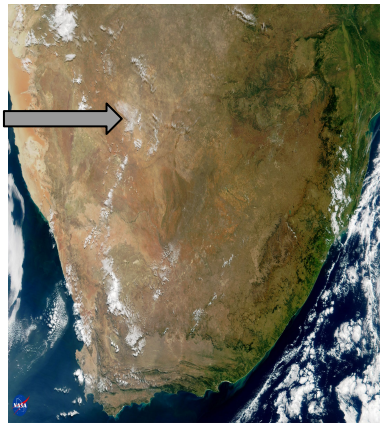

2.)_____

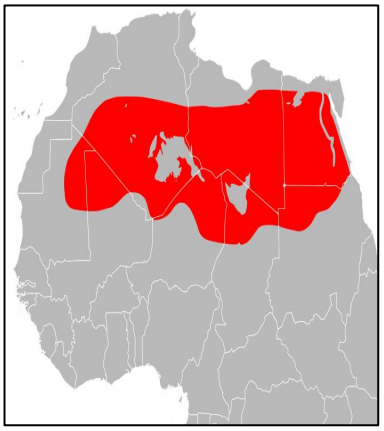

3.)_____

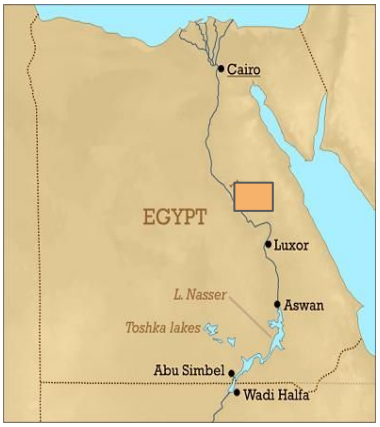

4.)_____

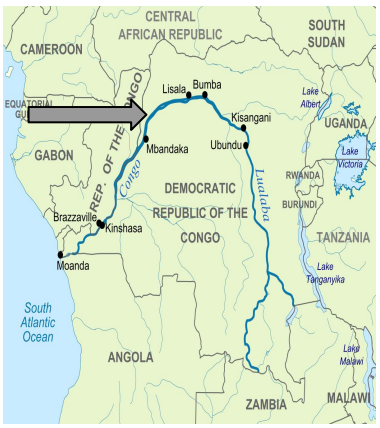

5.)_____

Part C: Fill in the blank with the physical feature that best fits the statement.

1.) _____ Stands for “border” or “margin.”

2.)_____ Separates the coastal regions from the Sahara.

3.)_____ Not a “true” desert because it receives 3 to 10 inches of rain a year.

4.)_____ It is the largest desert in the world.

5.)_____ Has a hot, humid climate and is in at least 37 countries.

6.)_____ Has hot, dry grasslands and home to many large wildlife.

7.)_____ It is the second longest river in Africa.

8.) _____ Provides water for Egypt and Sudan.

9.)_____ One of the deepest and largest freshwater lakes in the world.

10.)_____ Flows through a large delta called the "Oil Delta."

11.)_____ Located in Central Africa and the White Nile starts here.

Part D: Circle True or False for each statement.

1.)(True, False) The Kalahari Desert is located in southwestern Africa.

2.)(True, False) The Sahara cover one-third of the continent.

3.)(True, False) The Sahel has many mountains and hills.

4.)(True, False) The African Savanna is the largest in the world.

5.)(True, False) The Congo River starts at Lake Victoria.

6.)(True, False) The Niger River does not flow through Nigeria.

7.)(True, False) The Nile River is provides a source of irrigation for agriculture.

8.)(True, False) The three countries Lake Victoria is in are Tanzania, Uganda, and Egypt.

9.)(True, False) The Rainforest in Africa, The Congo, is the largest rainforest in the world.

10.)(True, False) The Atlas Mountains are located in Northern Africa.

Part E: Answer each questions fully and use details from your notes to support your answer.

1.)What are two disadvantages that the Sahara has for the people that live there?

2.) What are three advantages that the Rainforest provides for people the live there?

3.) Compare the Nile River and Lake Victoria. Include way that each provides advantages for the people that live in those areas.